Name Date

# TELLING THE TIME - O'CLOCK SHEET 1

Write the correct time underneath each clock. The first one has been done for you. Escribe la hora correcta en cada reloj.

| | | |
|---|---|---|
| 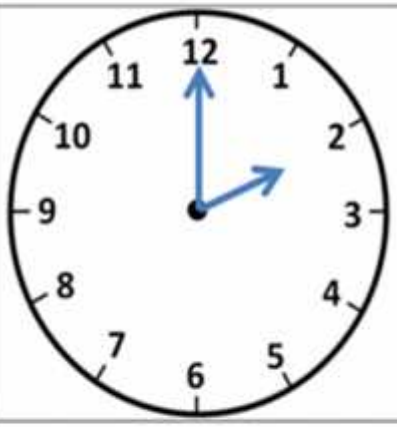 | 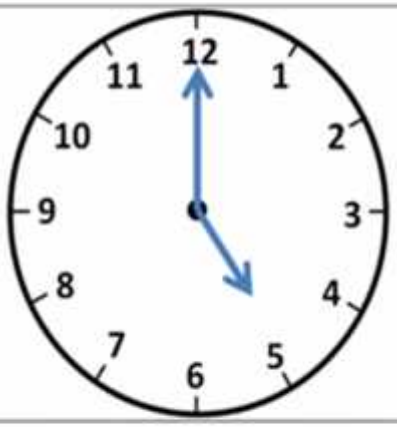 | 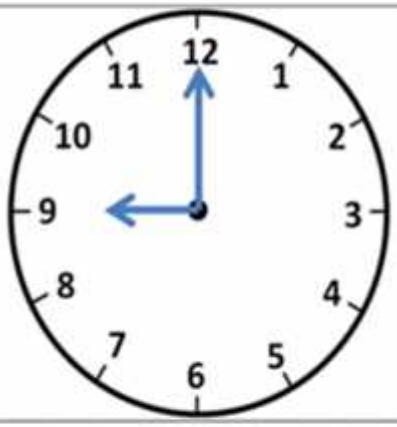 |
| 2 o'clock | ____ o'clock | ____ o'clock |
| 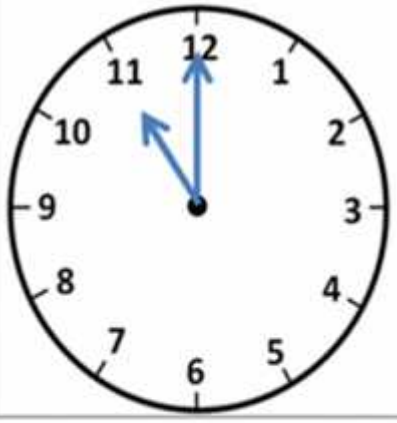 | 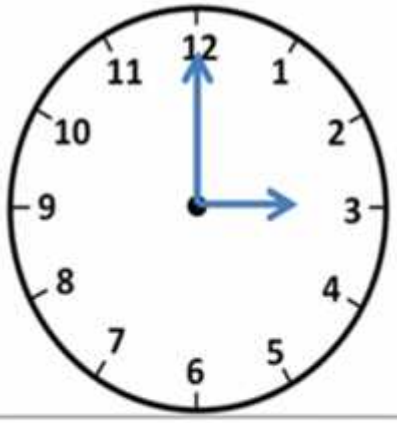 | 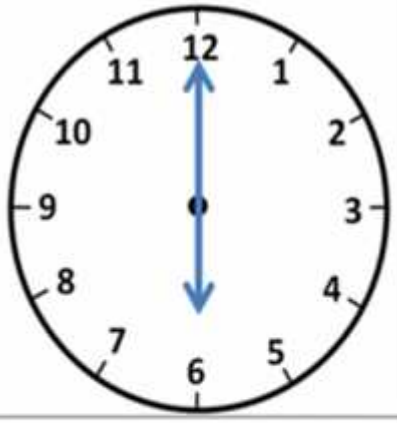 |
| ____ o'clock | ____ o'clock | ____ o'clock |

# What time is it?

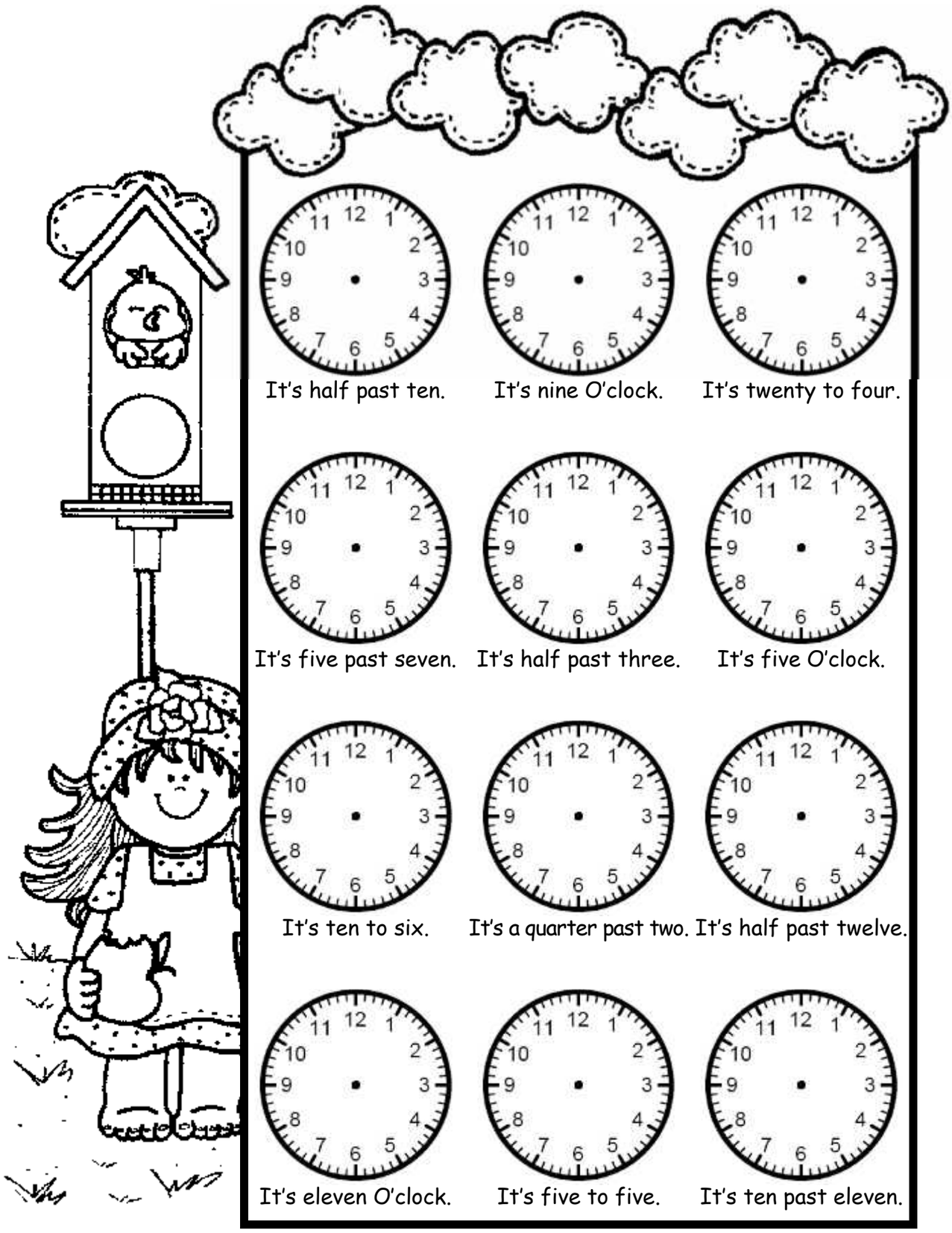

*Draw the hands on the clocks.*

# Let's help her!

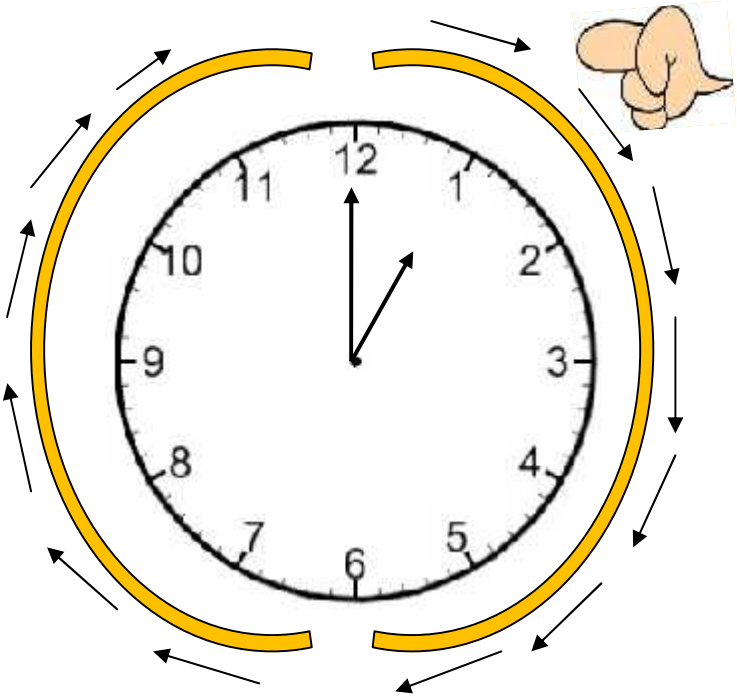

What time is it?

It's one o'clock.

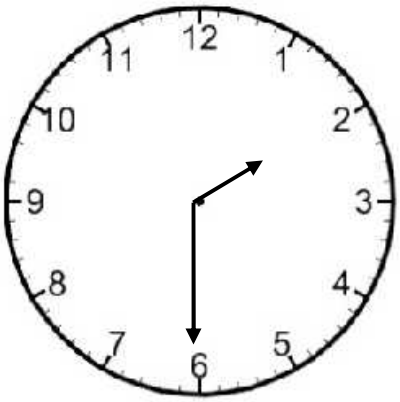

What time is it?

It's half past two.

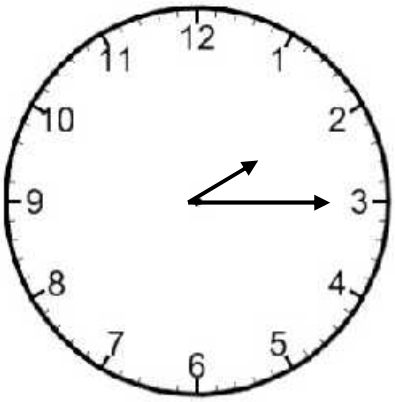

What time is it?

It's a quarter past two.

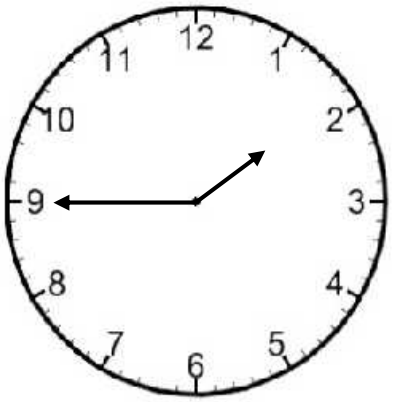

What time is it?

It's a quarter to two.

What time is it? Write complete sentences next to each clock.

1 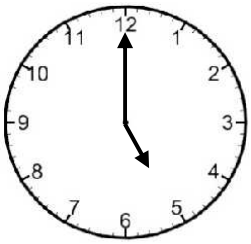

_____

2 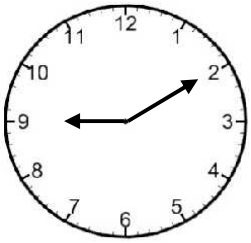

_____

3 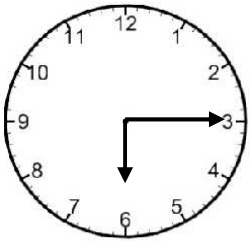

_____

4 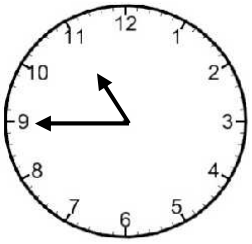

_____

5 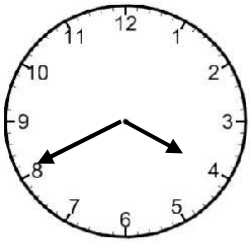

_____

6 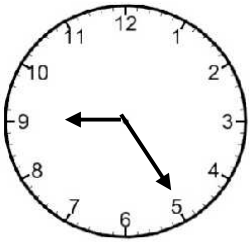

_____

7 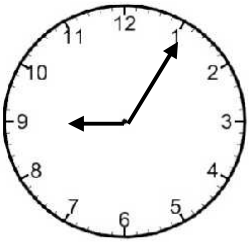

_____

Now do the opposite – draw the clock hands.

1 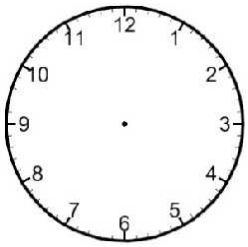

It's four o'clock.

2 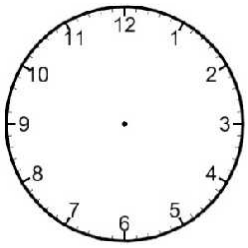

It's five past eight.

3 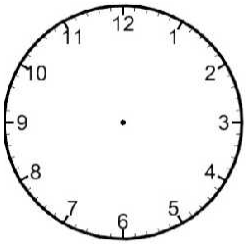

It's two to two.

4 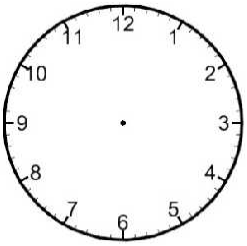

It's half past six.

5 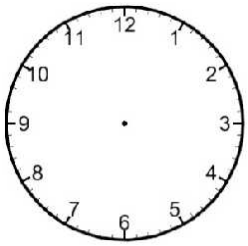

It's twenty to three.

6 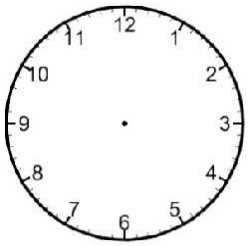

It's a quarter to nine.

7 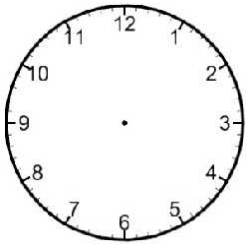

It's twelve o'clock.

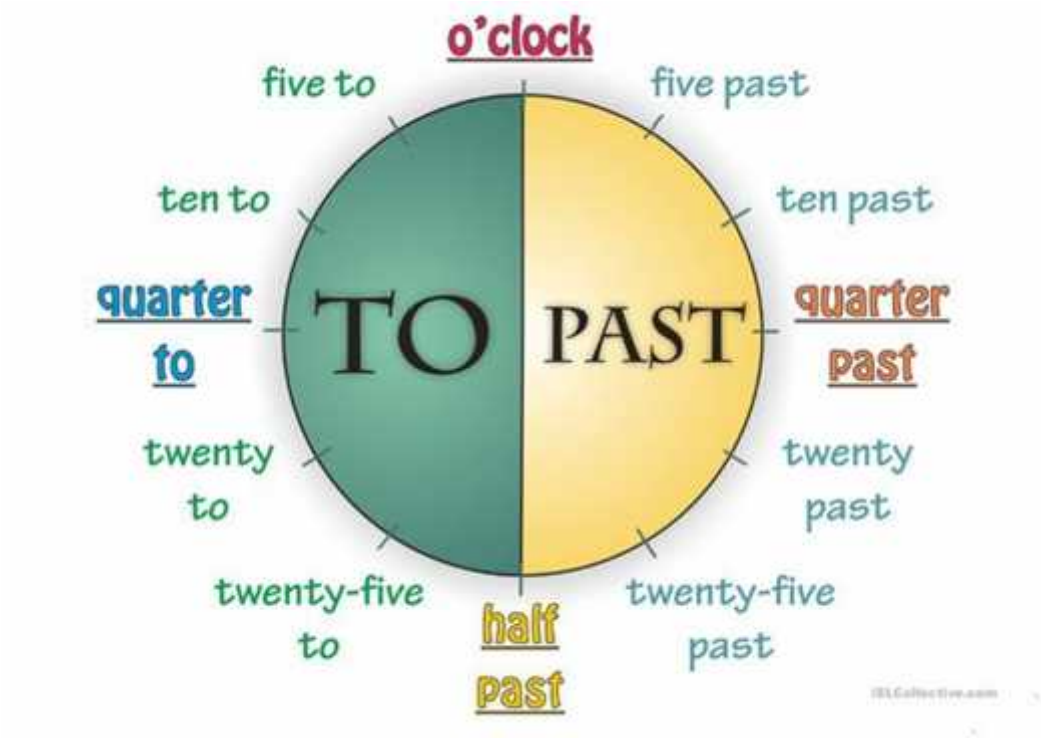
o'clock
five to
five past
ten to
ten past
quarter to
TO
PAST
quarter past
twenty to
twenty past
twenty-five to
half past
twenty-five past

---

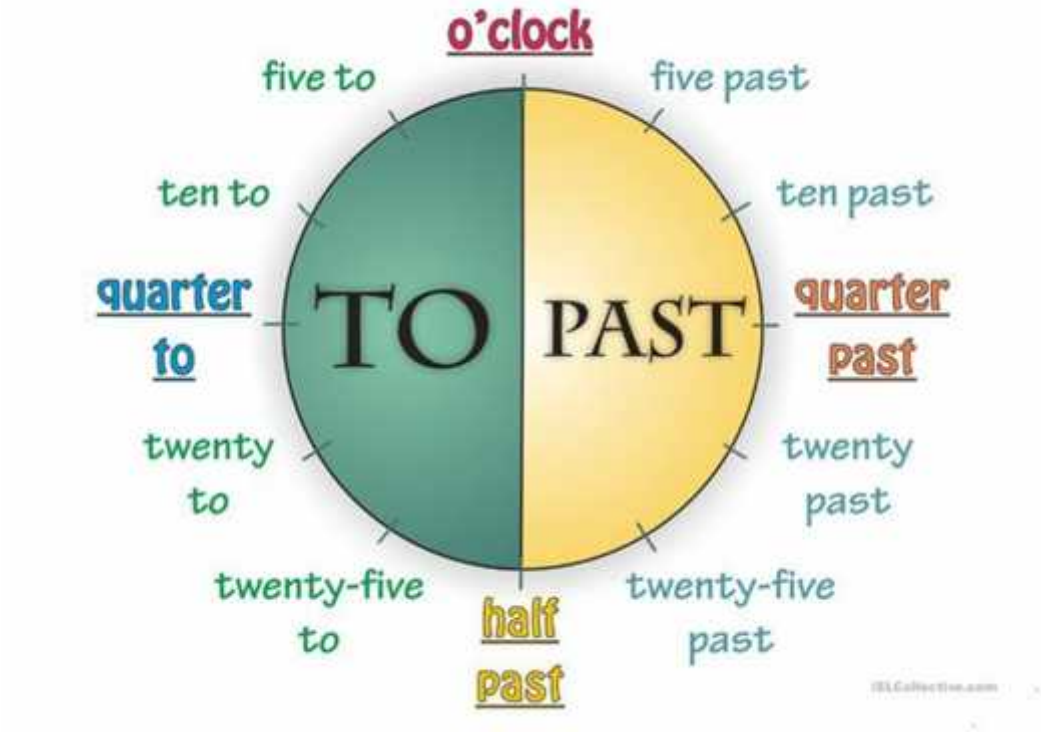
o'clock
five to
five past
ten to
ten past
quarter to
TO
PAST
quarter past
twenty to
twenty past
twenty-five to
half past
twenty-five past